INDIAN SCHOOL NIZWA - WORKSHEET

MATHEMATICS

CH-7 MEASUREMENT

Name: _____ **Date:**_____ **Class: I Sec:** ___

1. Colour the one which holds more.

(a)

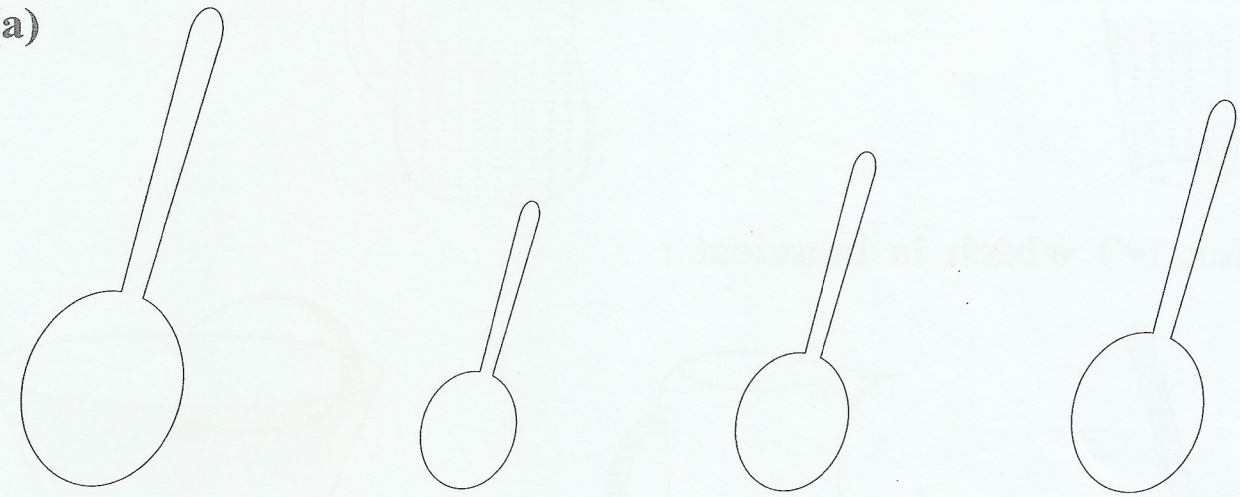

(b)

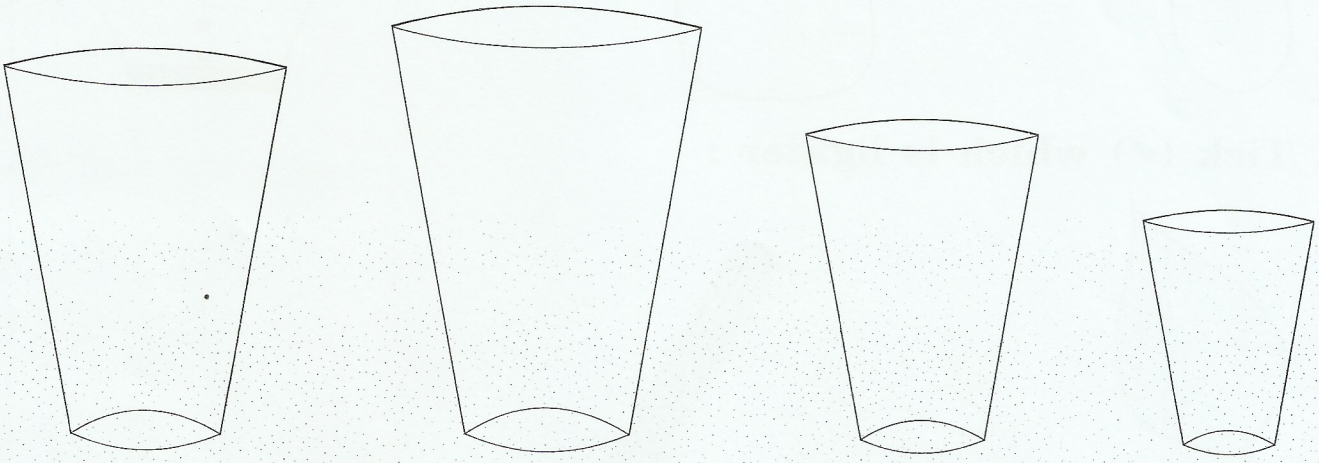

(c)

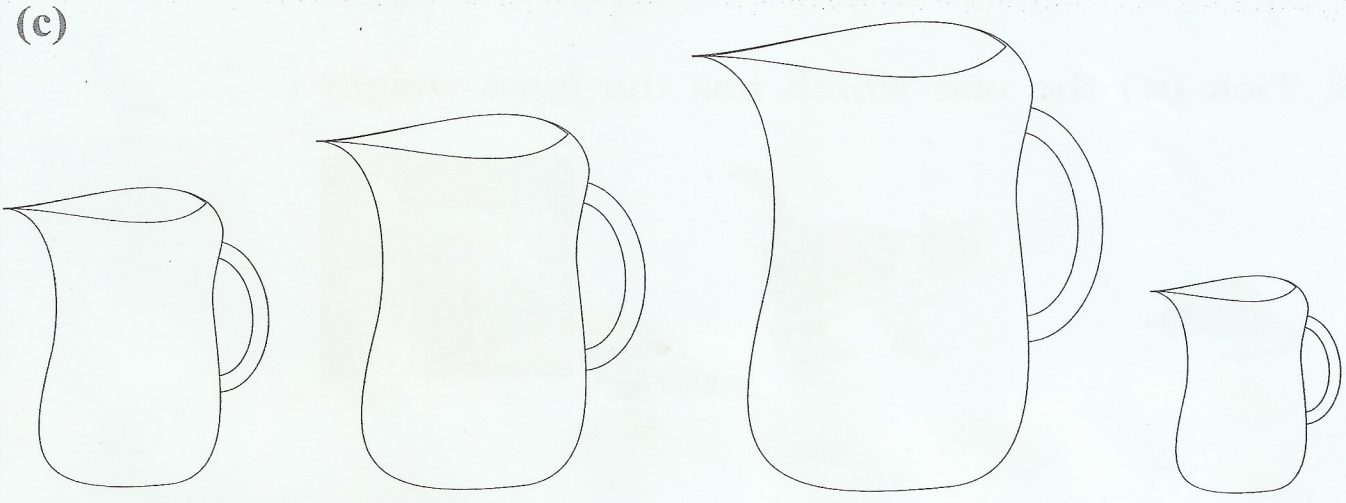

2.

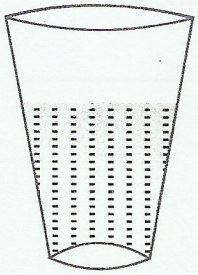

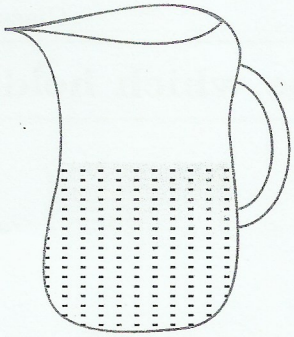

Tick (✓) which is heavier :

3.

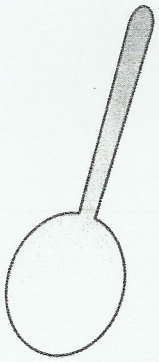

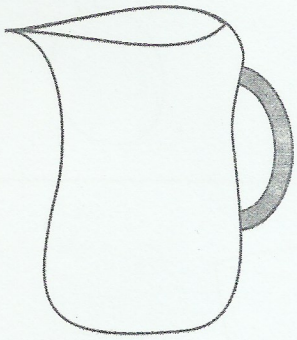

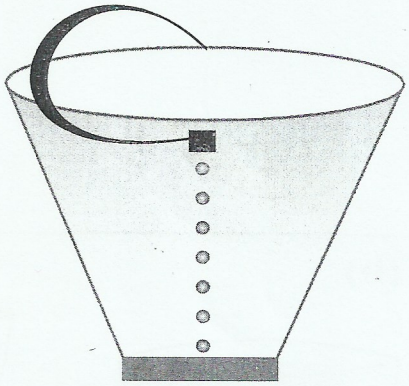

Tick (✓) which is heaviest :

4.

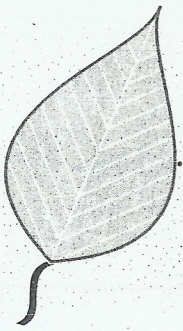

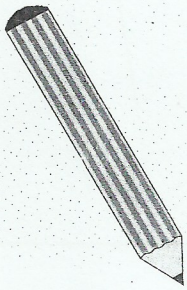

Tick (✓) which is lighter :

5.

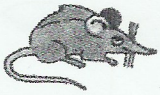

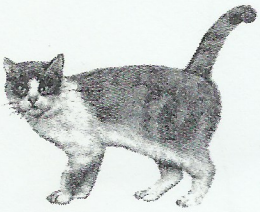

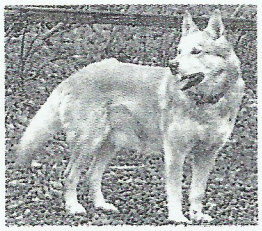

Tick (✓) the one which has the least weight :